Commutative Property

Look at the pictures and fill in the missing numbers.

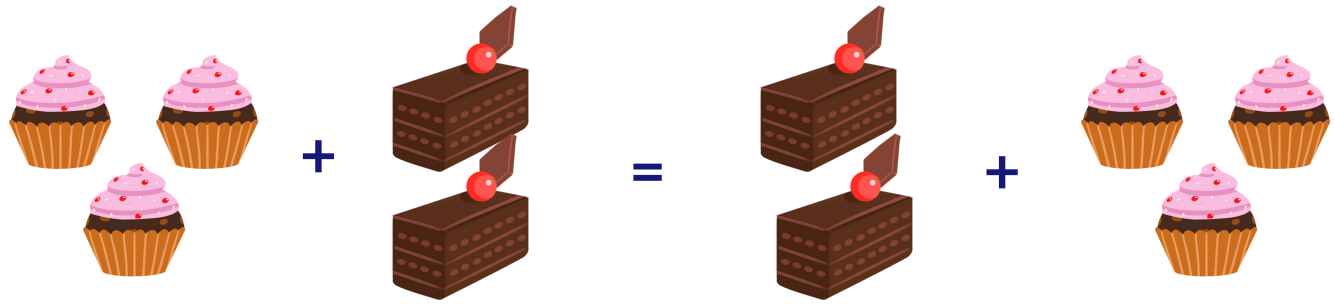

3 + 2 = 2 + ☐

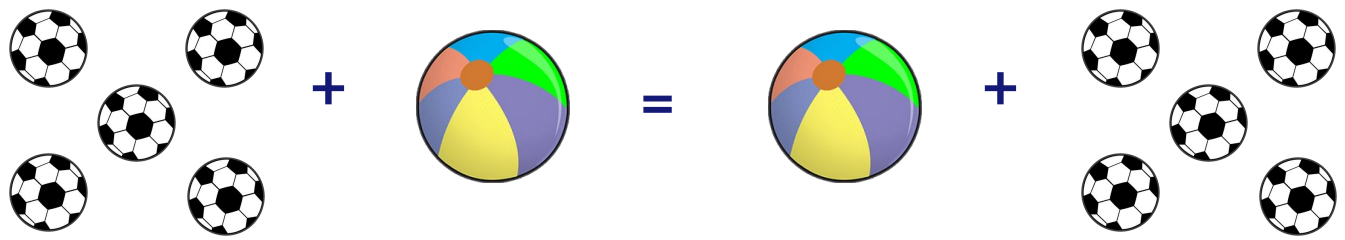

5 + ☐ = ☐ + ☐

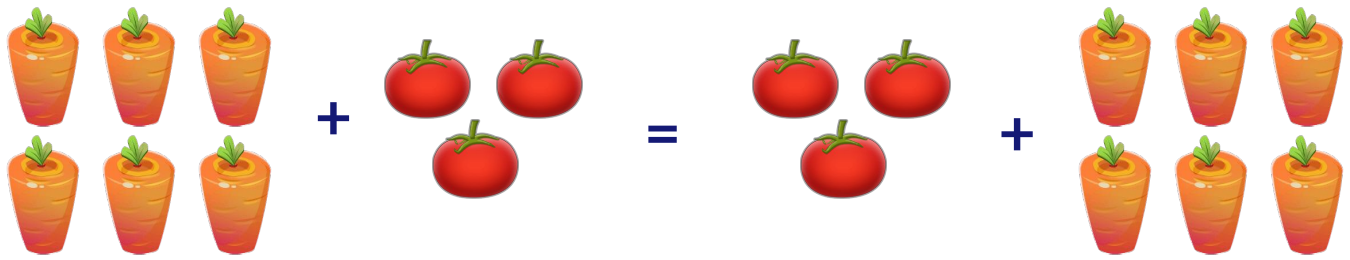

☐ + ☐ = ☐ + ☐