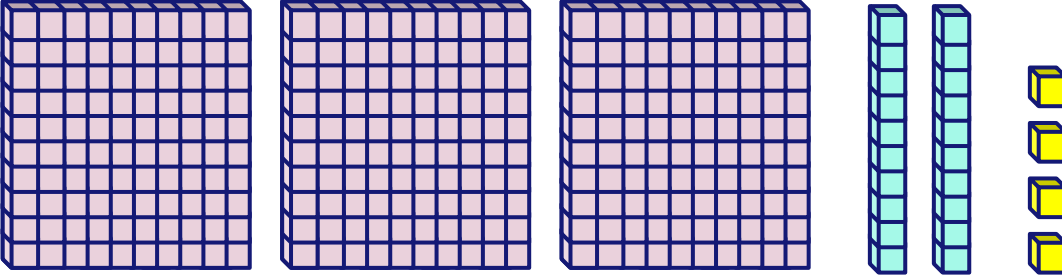
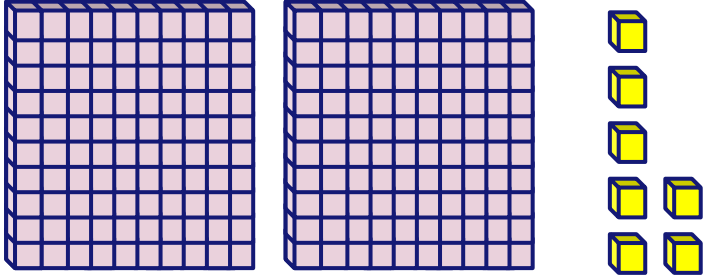


Base Ten Blocks

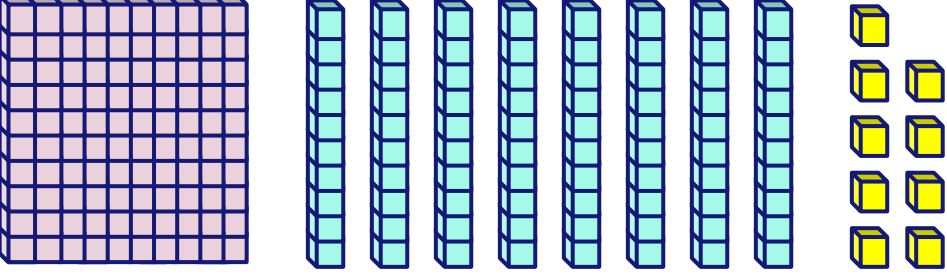
Write the number represented by the base ten blocks shown on the left.



Three large pink 10x10 blocks (hundreds), two vertical cyan rods (tens), and four small yellow cubes (ones).



Two large pink 10x10 blocks (hundreds) and five small yellow cubes (ones).



One large pink 10x10 block (hundred), ten vertical cyan rods (tens), and five small yellow cubes (ones).