Guess the Time (A)

The clock has lost its minute hand. Can you guess the time using the hour hand?

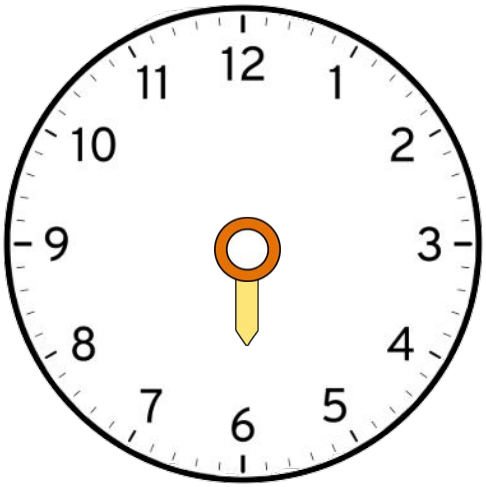

Almost 10

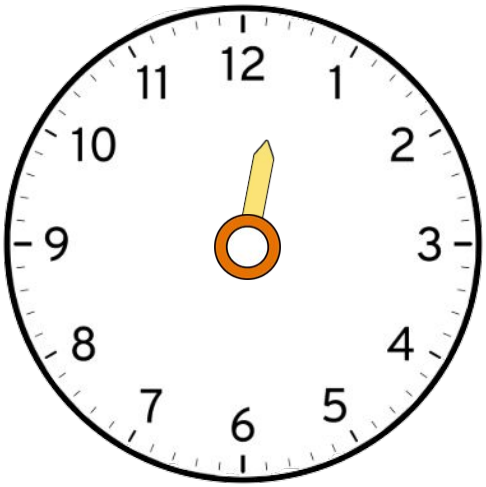

6 o'clock

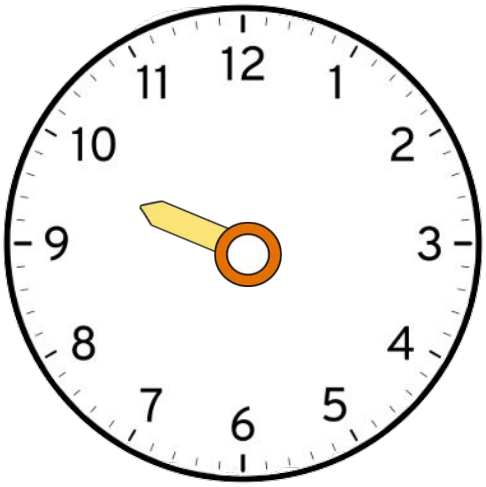

Little past 12