Let's Add the Dots

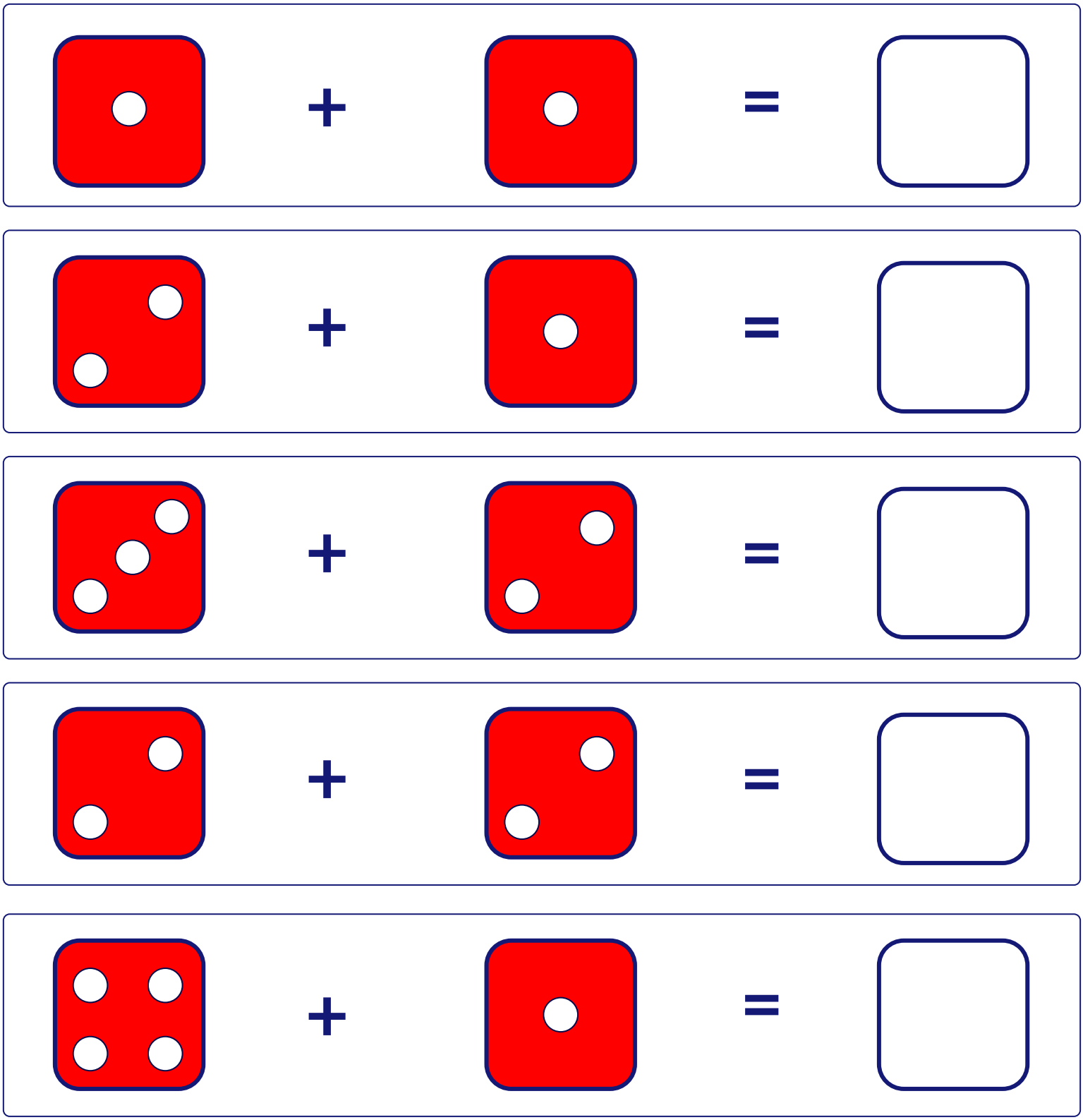

Count and write the total number of dots on the right as shown.